Minibeast matching

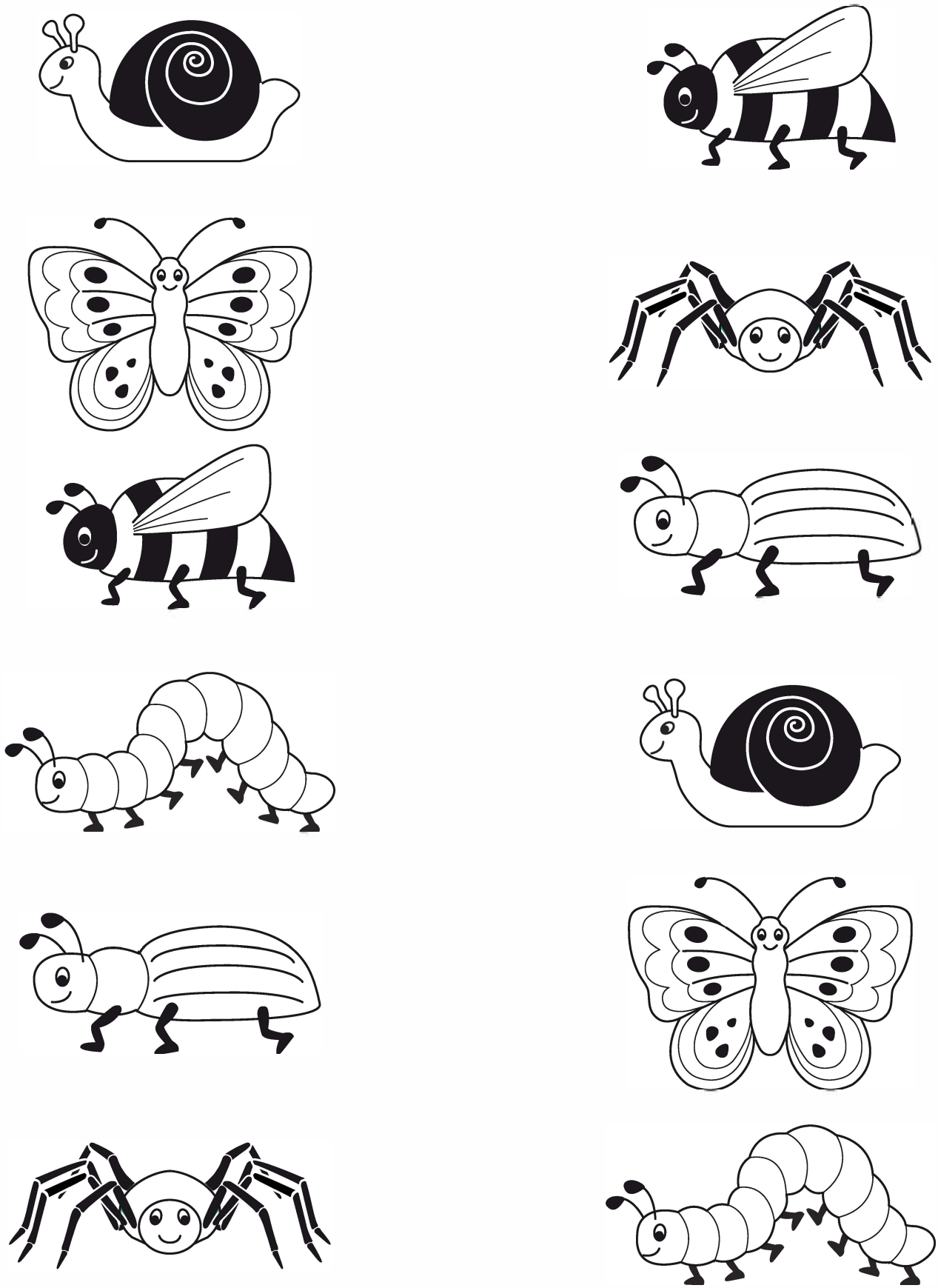

Can you match the minibeasts? Draw a line to match the pairs.

© copyright Lanka Kade (UK) Ltd. 2020

Minibeast maths

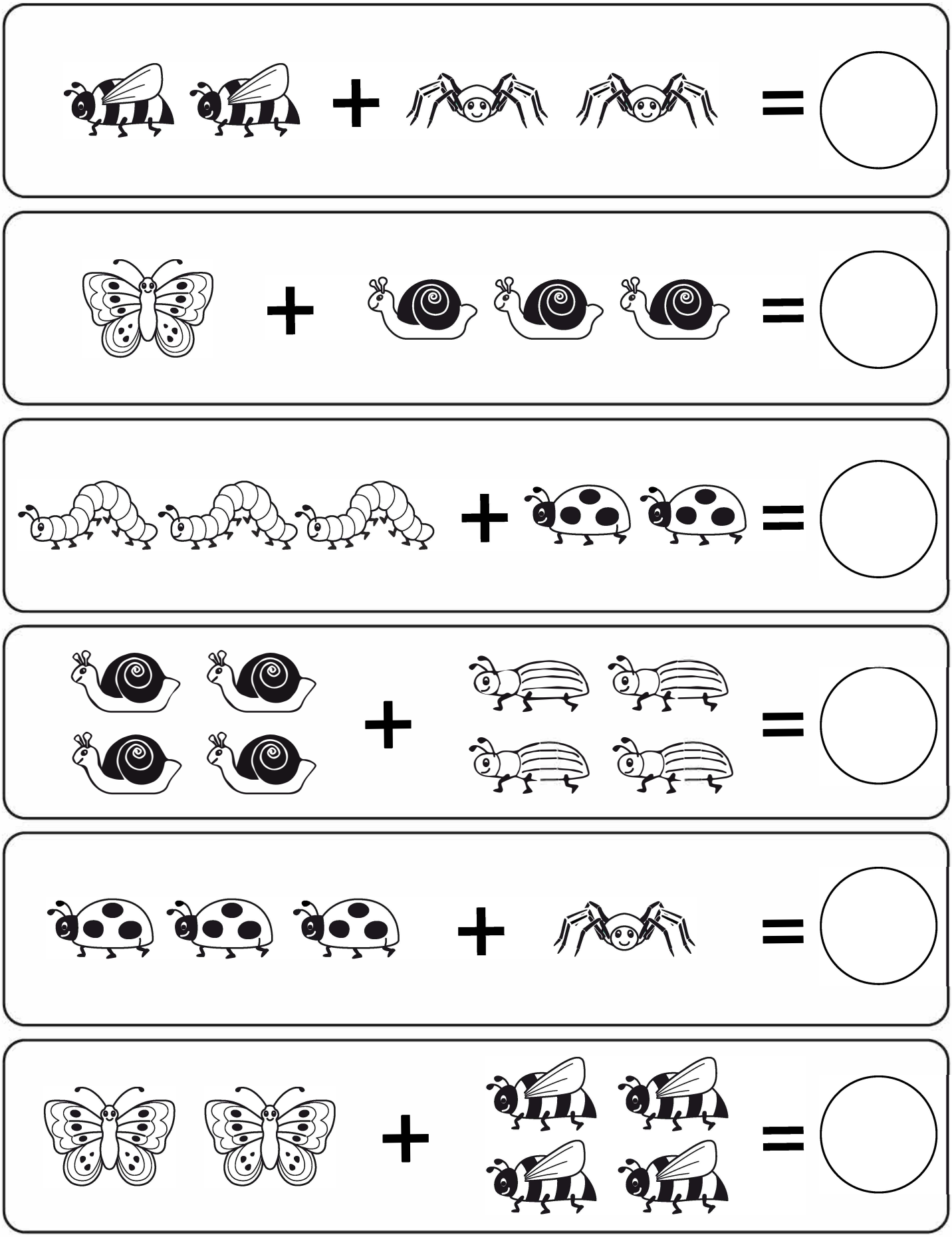

© copyright Lanka Kade (UK) Ltd. 2020

Minibeast colour and count

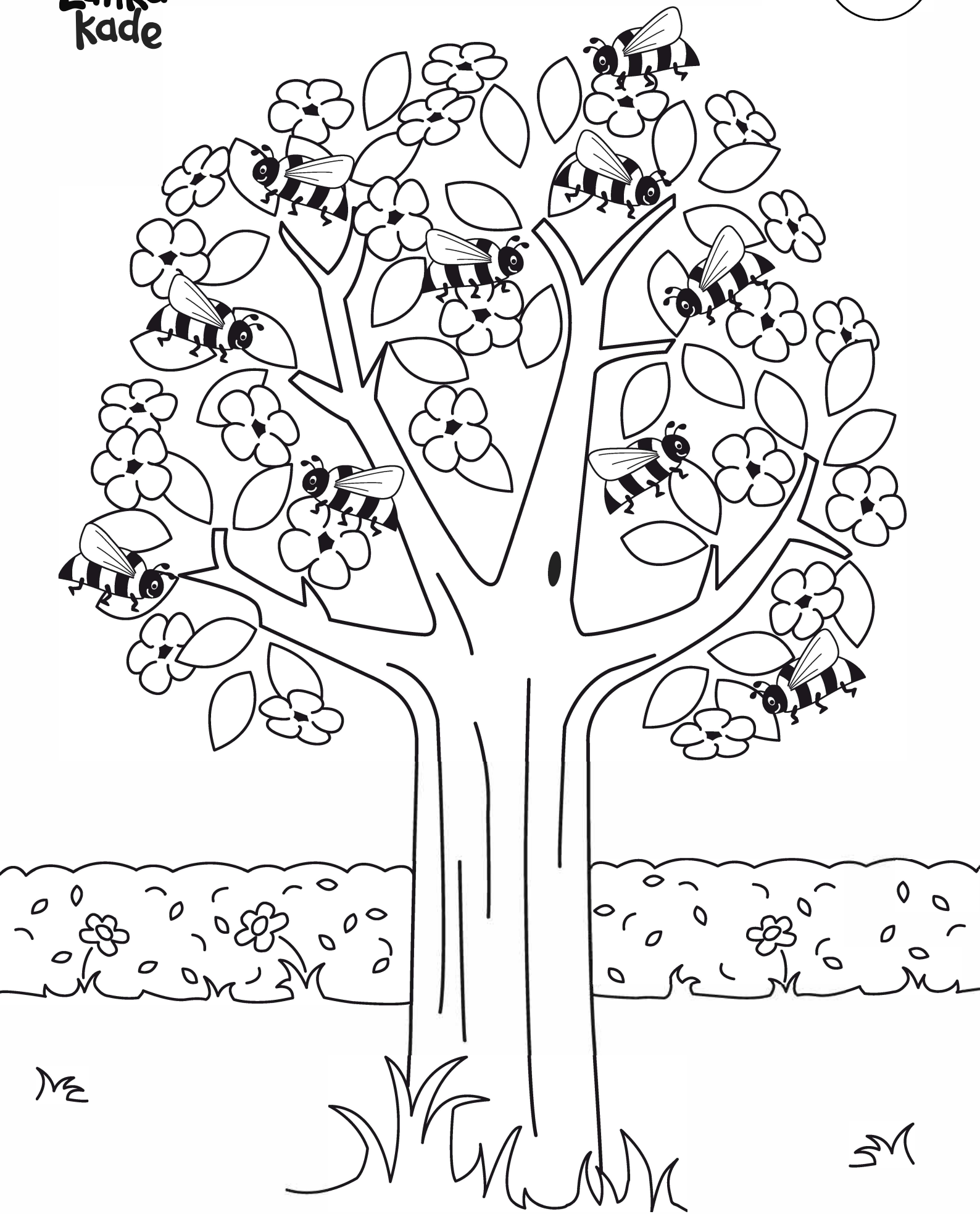

How many bees are in the tree?

© copyright Lanka Kade (UK) Ltd. 2020

Minibeast dot to dot

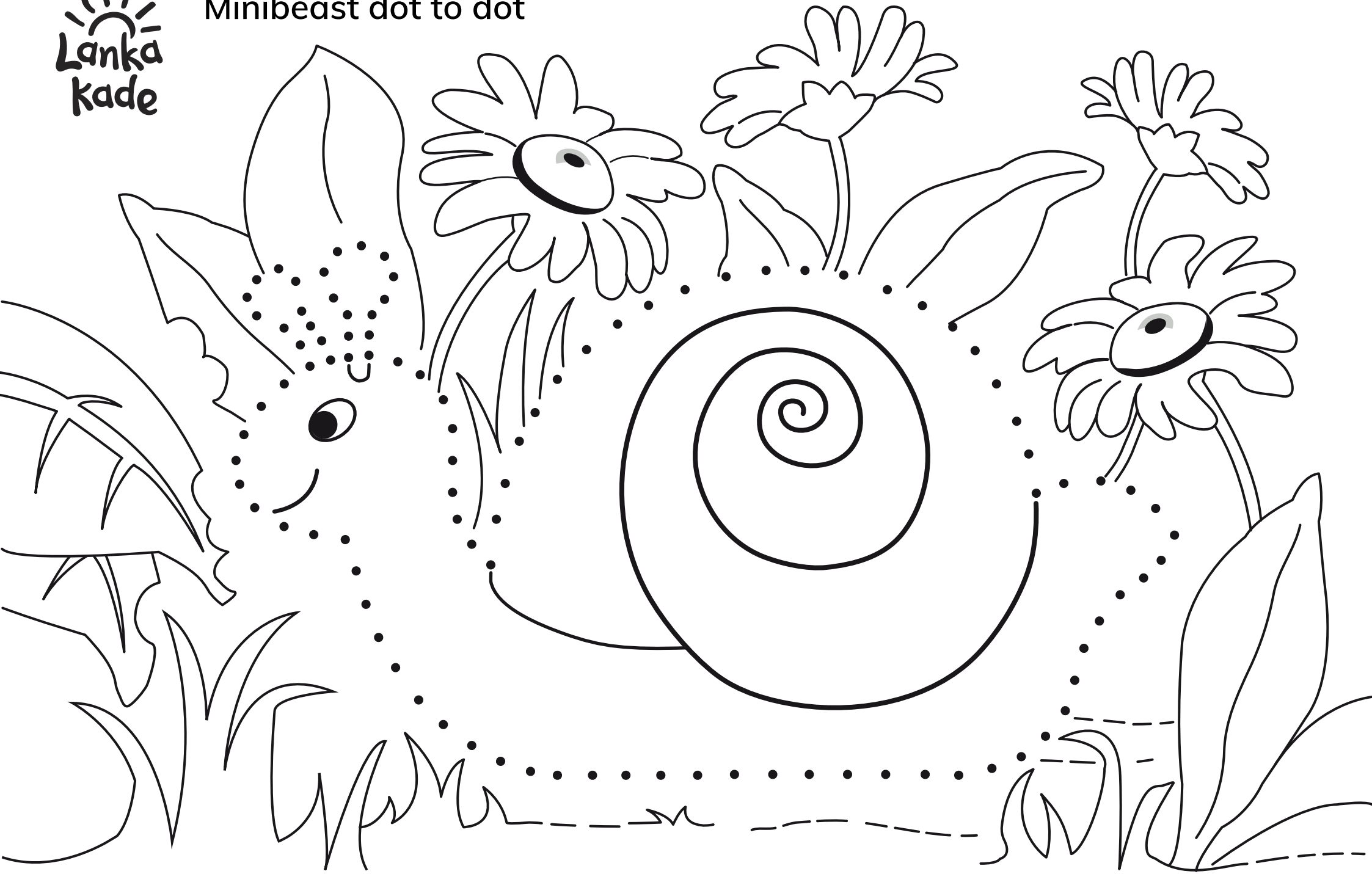

© copyright Lanka Kade (UK) Ltd. 2020

Minibeast count to 5

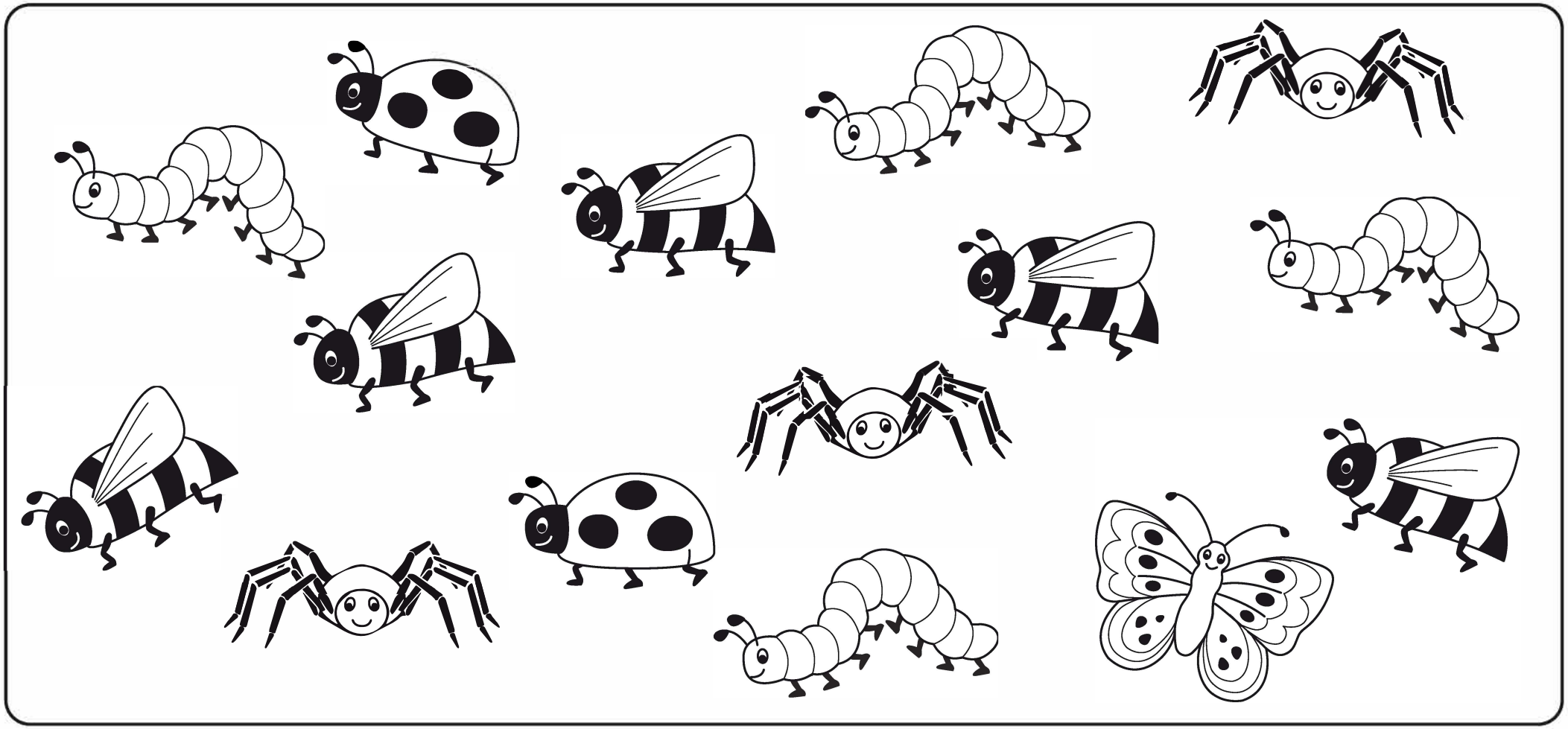

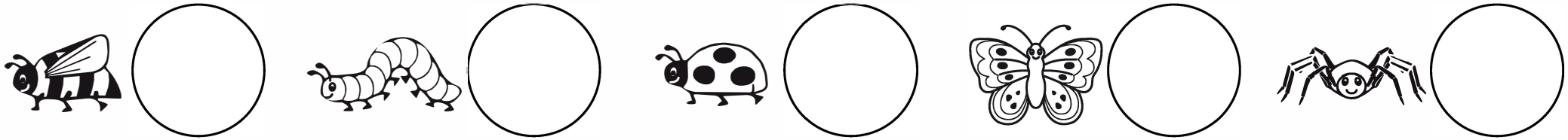

How many of each minibeast can you count in the box? Write the number in the circle at the bottom.

© copyright Lanka Kade (UK) Ltd. 2020